Day 1

Revision

1 7 + 5 ☐

2 5 + 7 ☐

3 9 + 6 ☐

4 5 + 8 ☐

5 8 add 4 ☐

6 Write = (is the same as) or ≠ (is not the same as).

6 (5 + 1) ☐ 6 (3 + 3)

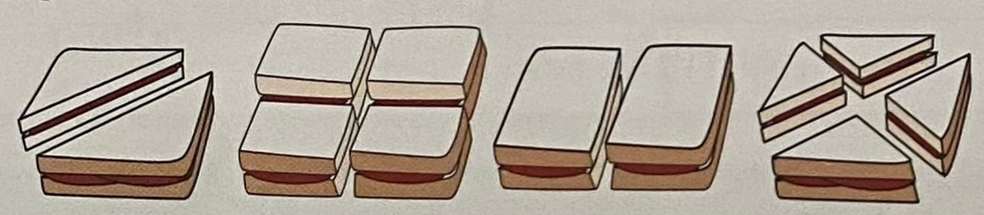

7 Circle the sandwiches that are cut into **quarters** (4 equal parts).

8 8 strawberries in a bowl.
Zoe ate 3.
How many left?

☐ − ☐ = ☐ strawberries

9 To brush your teeth takes about:

○ 1 hour ○ 1 day ○ 3 minutes

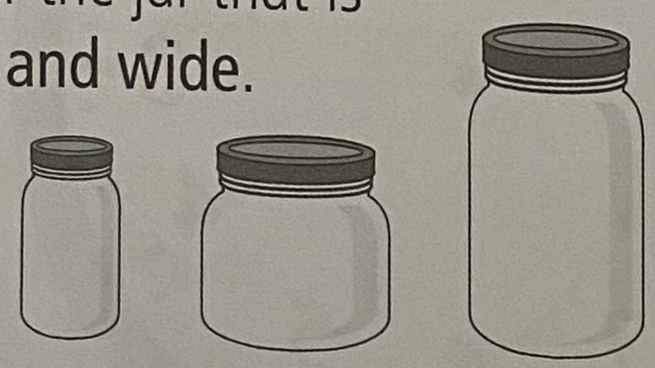

10 Colour the jar that is **short and wide.**

Day 2

Revision

1 7 + 6 ☐

2 9 add 3 ☐

3 8 + 4 ☐

4 7 + 4 ☐

5 9 + 8 ☐

6 Use = or ≠ .

○ (6 + 3) ☐ ○ (5 + 5)

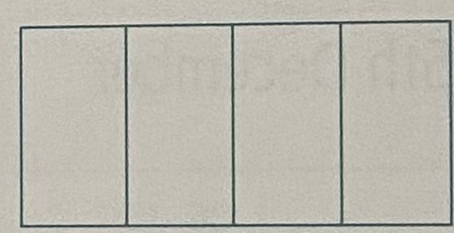

7 Colour **one quarter** of this shape.

8 Tom gave away 5 of his 7 kittens.
How many are left?

☐ − ☐ = ☐ kittens

9 Baking a cake takes about:

○ 1 minute ○ 1 hour ○ 1 day

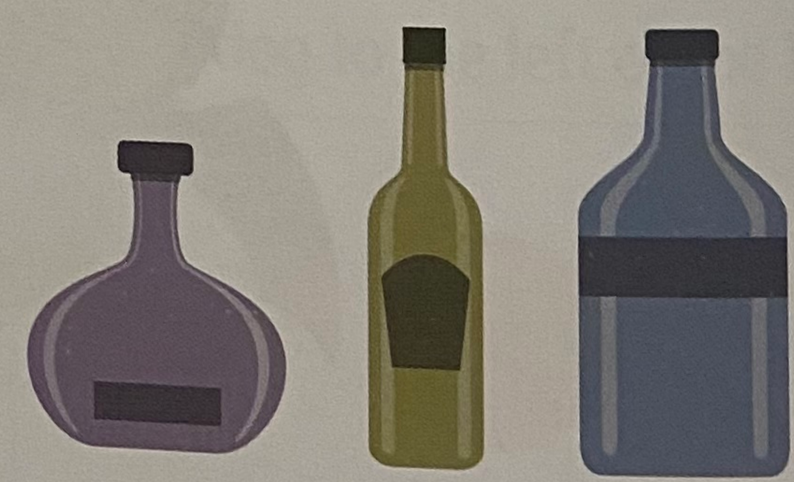

10 Circle the bottle that is **tall and narrow.**

Day 3

Revision

1 4 + 8

2 8 add 6

3 5 + 9

4 9 + 5

5 9 + 4

6 Use = or ≠ .

7 + 3 ☐ 9 + 1

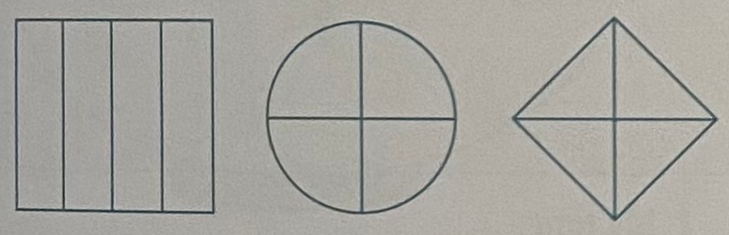

7 Colour **one quarter** of each shape.

8 30 people on the bus.
5 got off at the first stop.
How many people are left?

☐ − ☐ = ☐ people

9 The summer school holidays last about:

6 days 6 weeks 6 months

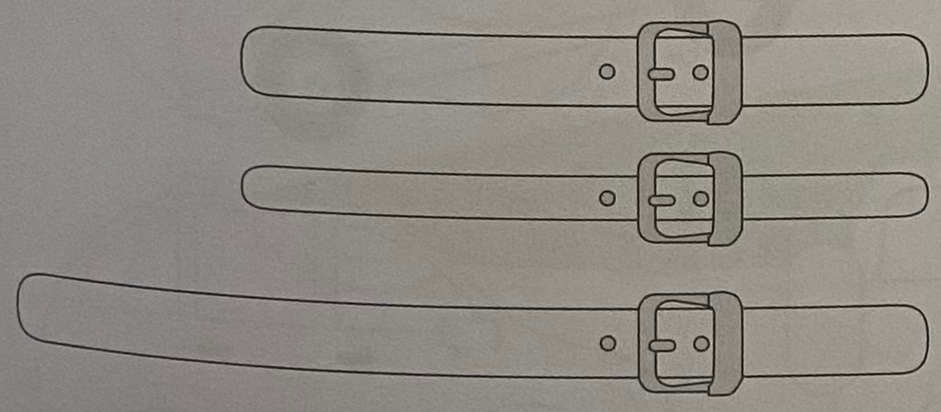

10 Colour the belt that is **short and narrow**.

Day 4

Revision

1 7 + 8

2 9 add 8

3 7 + 5

4 9 + 7

5 9 + 6

6 Use = or ≠ .

7 + 4 ☐ 5 + 6

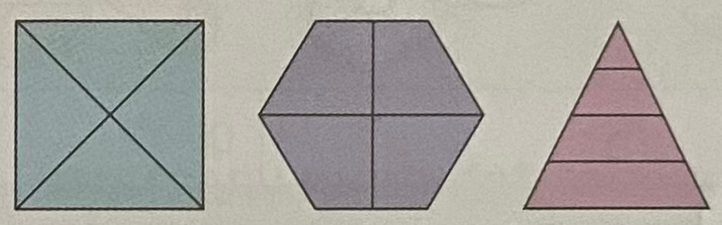

7 Circle the shape that does **not** show quarters.

8 James is 12 years old. His sister Ava is 8 years old. How many years older is James than his sister?

☐ years

9 To grow a tomato plant until it fruits takes about:

2 months 1 week 3 days

10 Draw a leaf that is **long and narrow**.

Day 5

1 9 + 3 ☐

2 8 + 5 ☐

3 5 + 8 ☐

4 8 + 7 ☐

5 6 + 8 ☐

6 Use = or ≠ .

5 + 4 ☐ 6 + 2

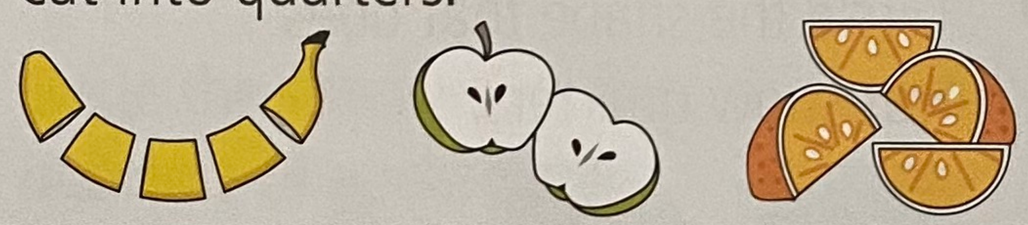

7 Circle the fruit that has been cut into quarters.

8 Mia had $20. She spent $5.
How much money does she have left?

$☐ − $☐ = $☐

9 To get a good nights sleep takes about:

2 hours 8 hours 1 day

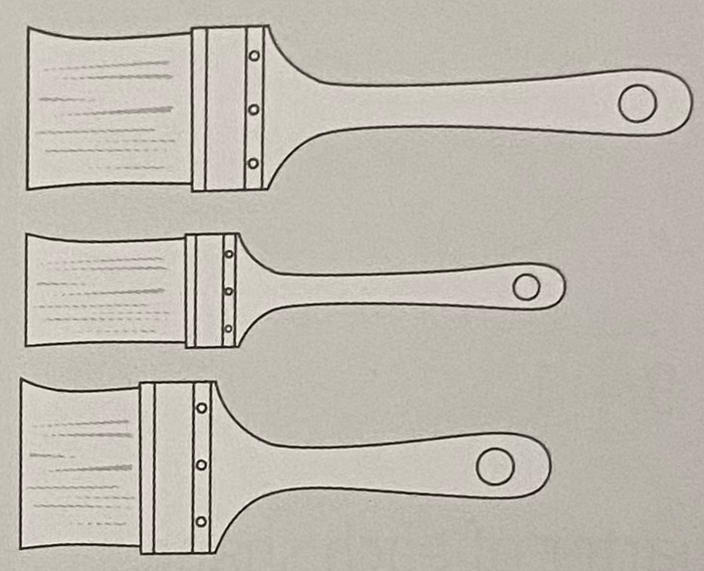

10 Colour the paint brush that is **short and wide.**

Q1–5: /5	Q6–10: /5	My time:

Think Box

Zoo Trip

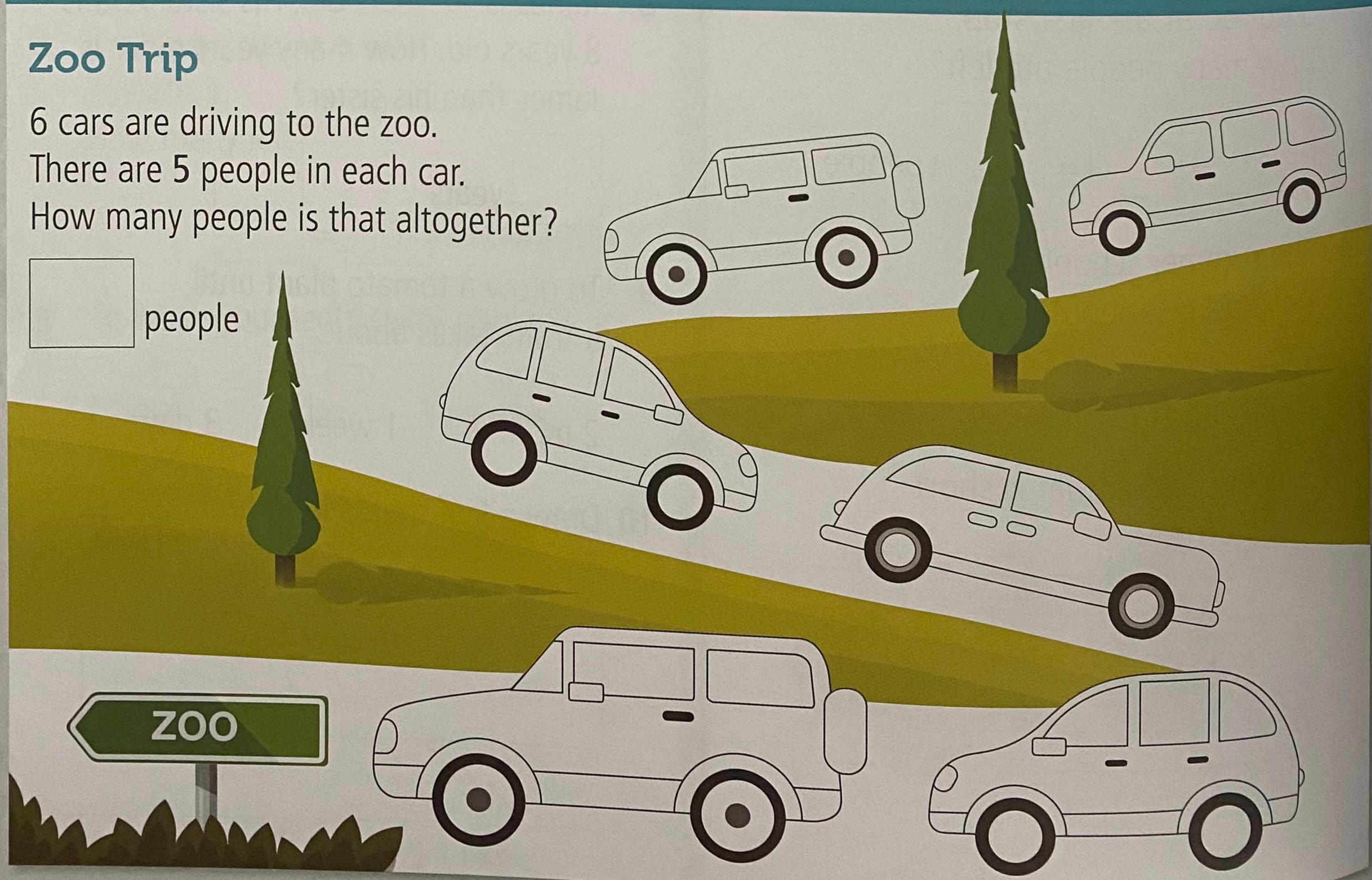

6 cars are driving to the zoo.
There are **5** people in each car.
How many people is that altogether?

☐ people